VERIFICA

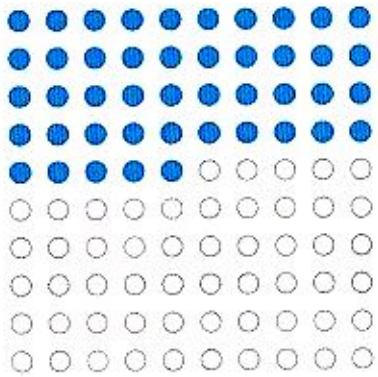

Colora ogni volta con tinte diverse le palline che occorrono per arrivare a **100**. Poi scrivi i numeri mancanti.

45

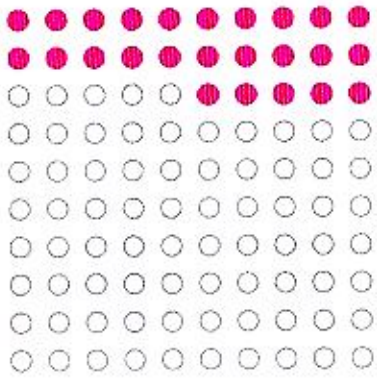

+ ..... = **100**

25

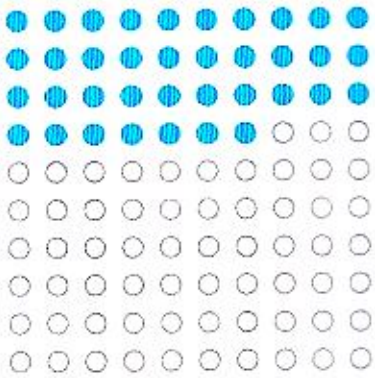

+ ..... = **100**

37

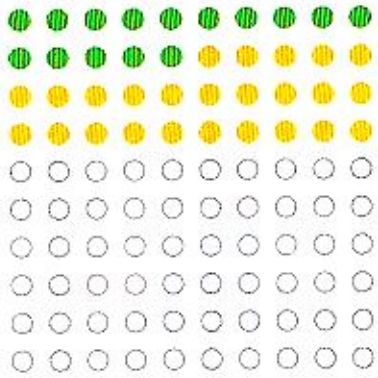

+ ..... = **100**

15

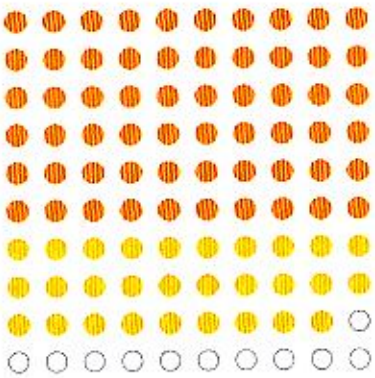

+ **25** + ... = **100**

60

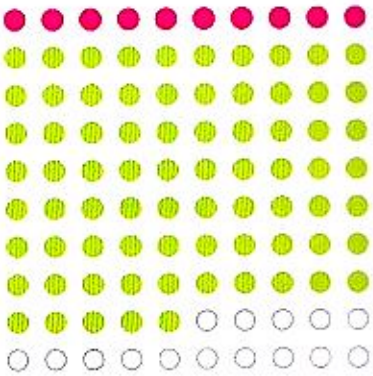

+ **29** + ... = **100**

10 + **75** + ... = **100**

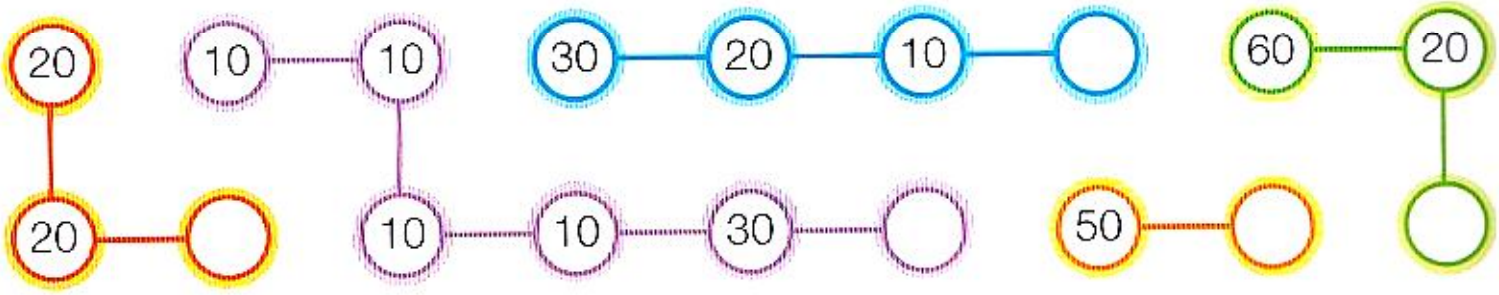

I numeri di ogni percorso colorato formano il **100**. Segui i percorsi e completa con le **decine** mancanti.

ALUNNO _____ **DATA** _____ **CLASSE** _____

©lamaestraenza.it